Activity 1

L.I—to know properties of 2D shapes.

Properties of 2D shape

Write the properties of the shapes.

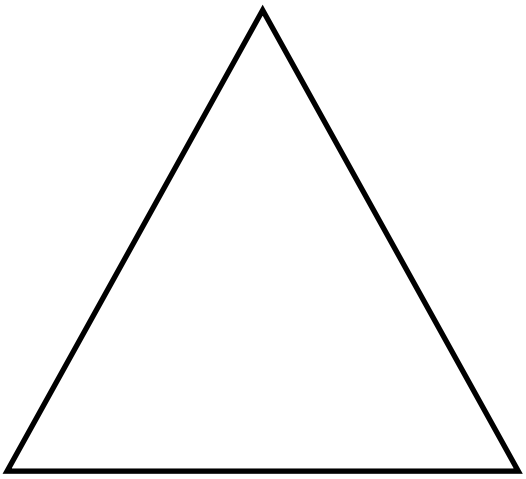

A triangle has _____ sides

A triangle has _____ corners.

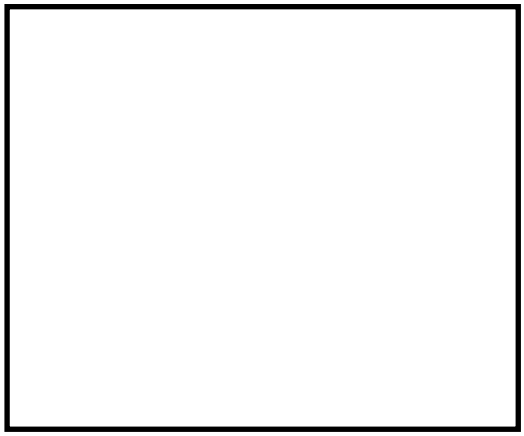

A square has _____ sides

A square has _____ corners.

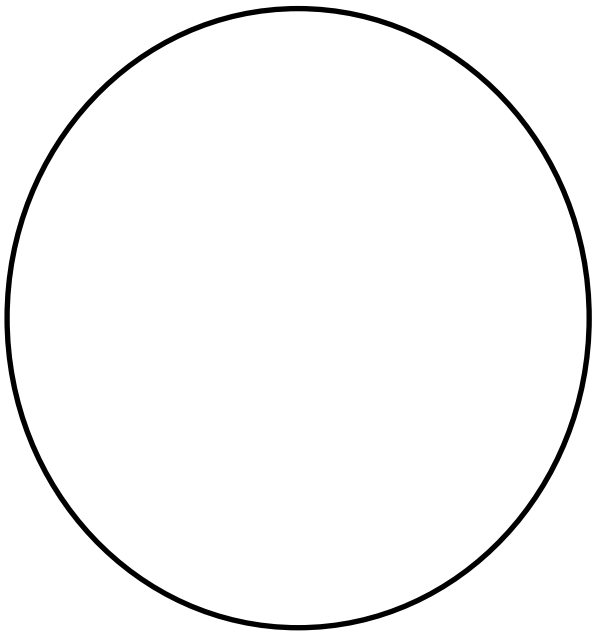

A circle has _____ sides

A circle has _____corners.

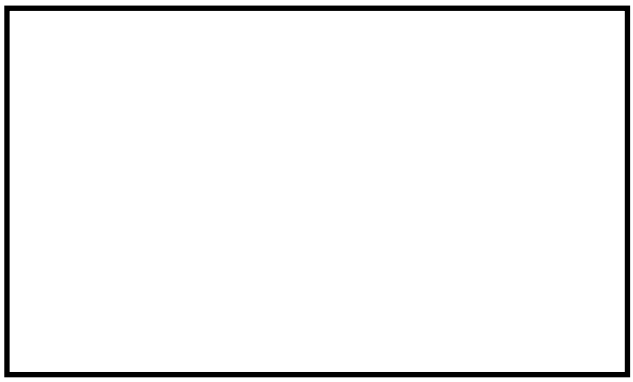

A rectangle has _____ sides

A rectangle has _____ corners.

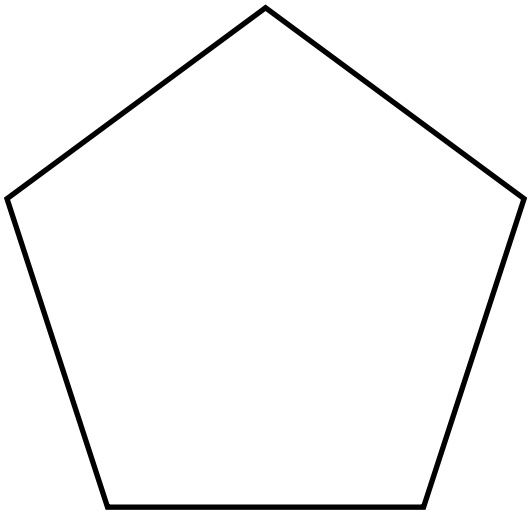

A pentagon has _____ sides

A pentagonhas _____ corners.

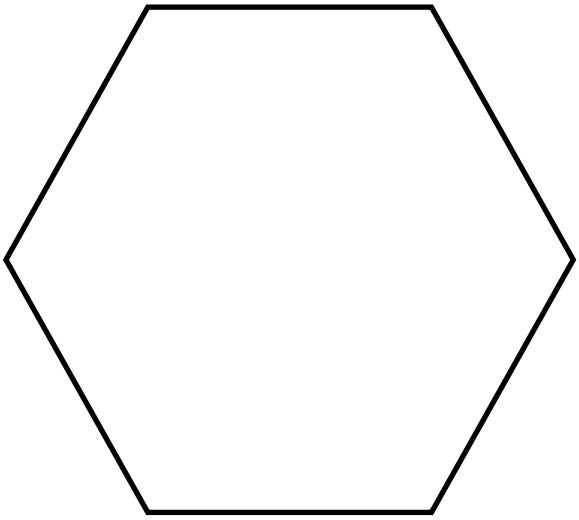

A hexagon has _____ sides

A hexagon has _____corners.