Name. . . . . Date. . . . . .

LI – To count back to complete subtraction sums

20 - 3 =	0 1 2 3 4 5 6 7 8 9 10 11 12 13 14 15 16 17 18 19 20
9 - 4 =	0 1 2 3 4 5 6 7 8 9 10 11 12 13 14 15 16 17 18 19 20
18 - 2 =	0 1 2 3 4 5 6 7 8 9 10 11 12 13 14 15 16 17 18 19 20
10 - 6 =	0 1 2 3 4 5 6 7 8 9 10 11 12 13 14 15 16 17 18 19 20
7 - 3 =	0 1 2 3 4 5 6 7 8 9 10 11 12 13 14 15 16 17 18 19 20
2 - 2 =	0 1 2 3 4 5 6 7 8 9 10 11 12 13 14 15 16 17 18 19 20
3 - 1 =	0 1 2 3 4 5 6 7 8 9 10 11 12 13 14 15 16 17 18 19 20
11 - 8 =	0 1 2 3 4 5 6 7 8 9 10 11 12 13 14 15 16 17 18 19 20
15 - 3 =	0 1 2 3 4 5 6 7 8 9 10 11 12 13 14 15 16 17 18 19 20
6 - 1 =	0 1 2 3 4 5 6 7 8 9 10 11 12 13 14 15 16 17 18 19 20